Build each block tower with the correct number of blocks.

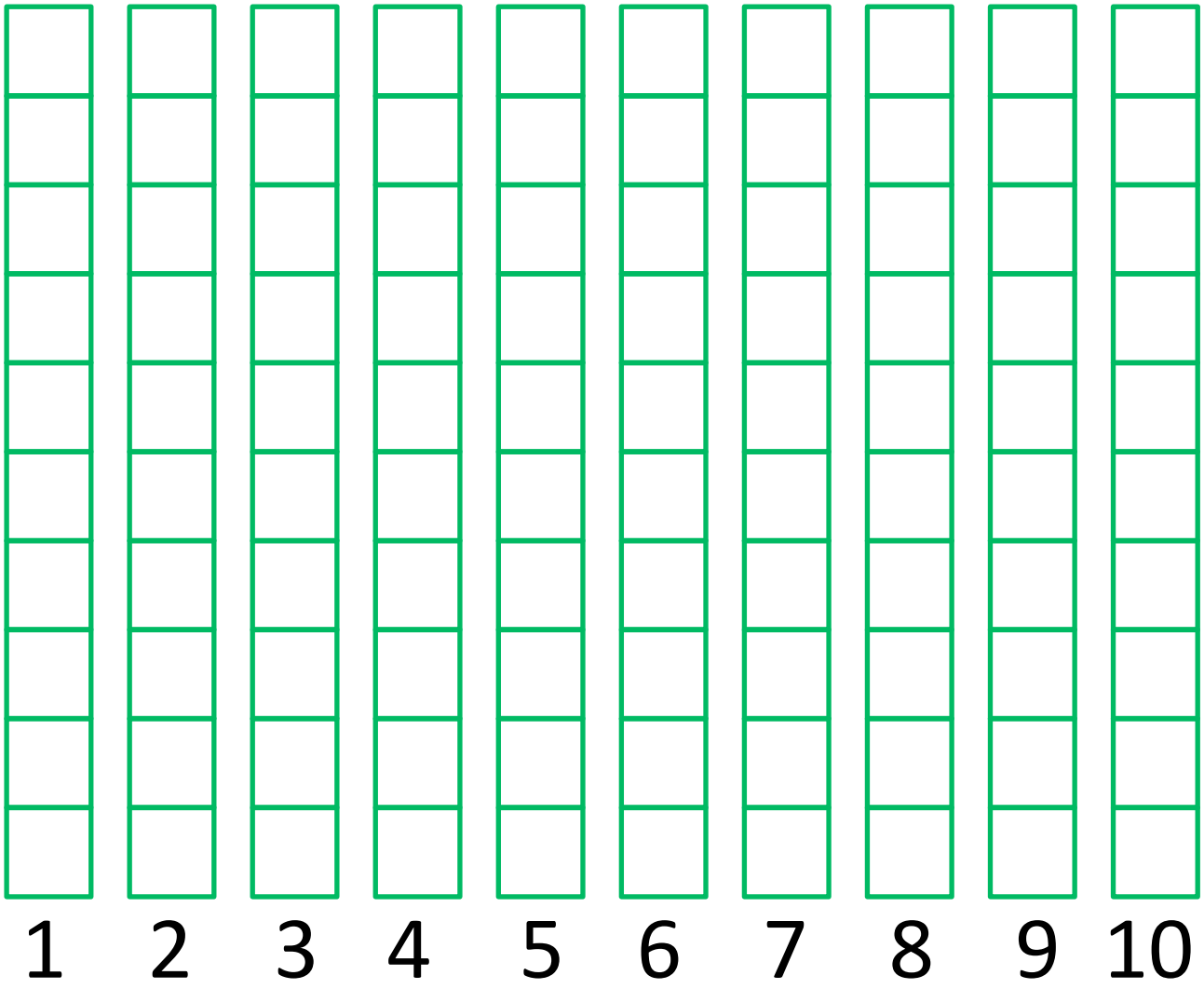

Build each block tower with the correct number of blocks.

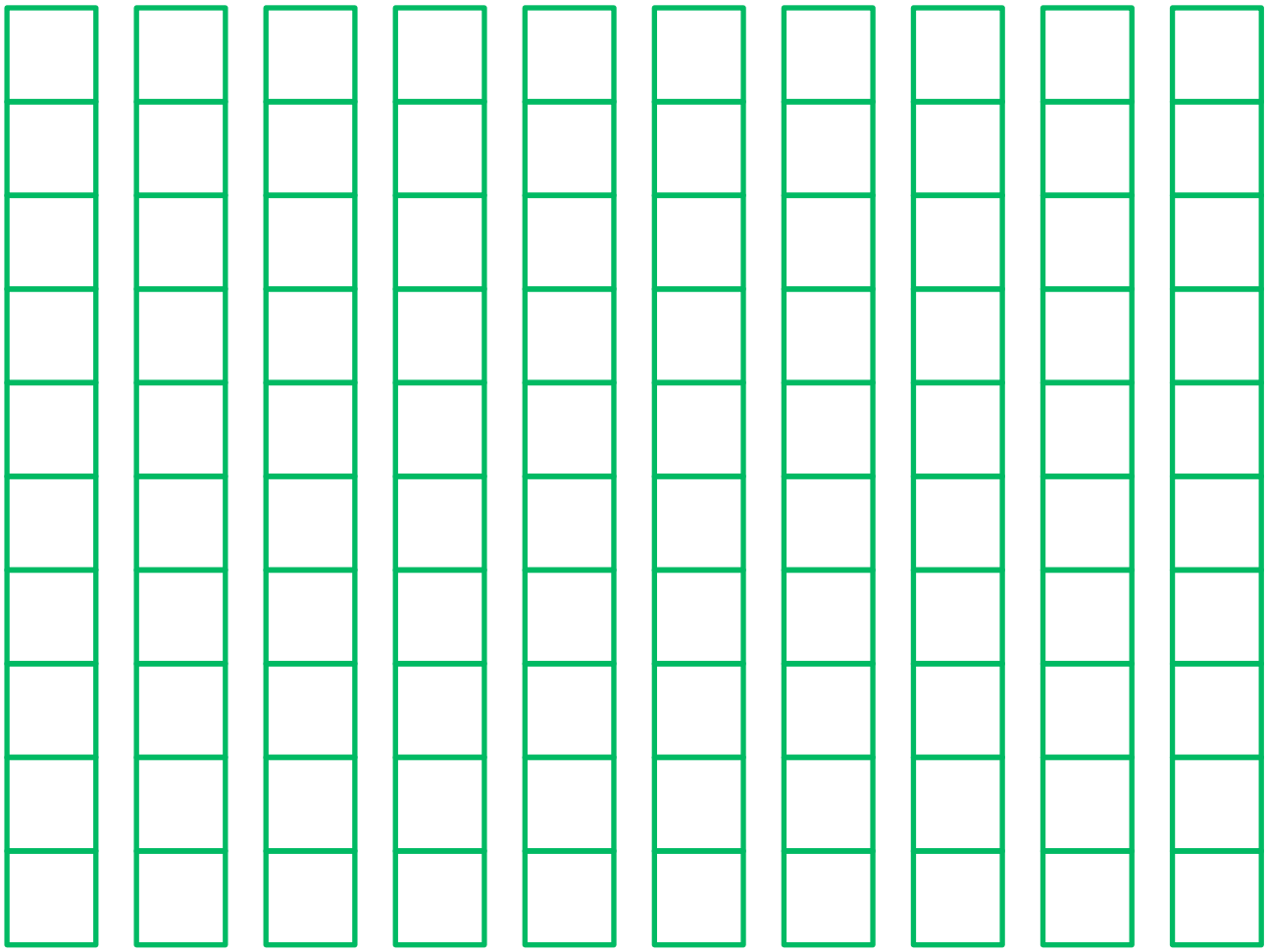

3 4 7 1 10 6 2 5 9 8

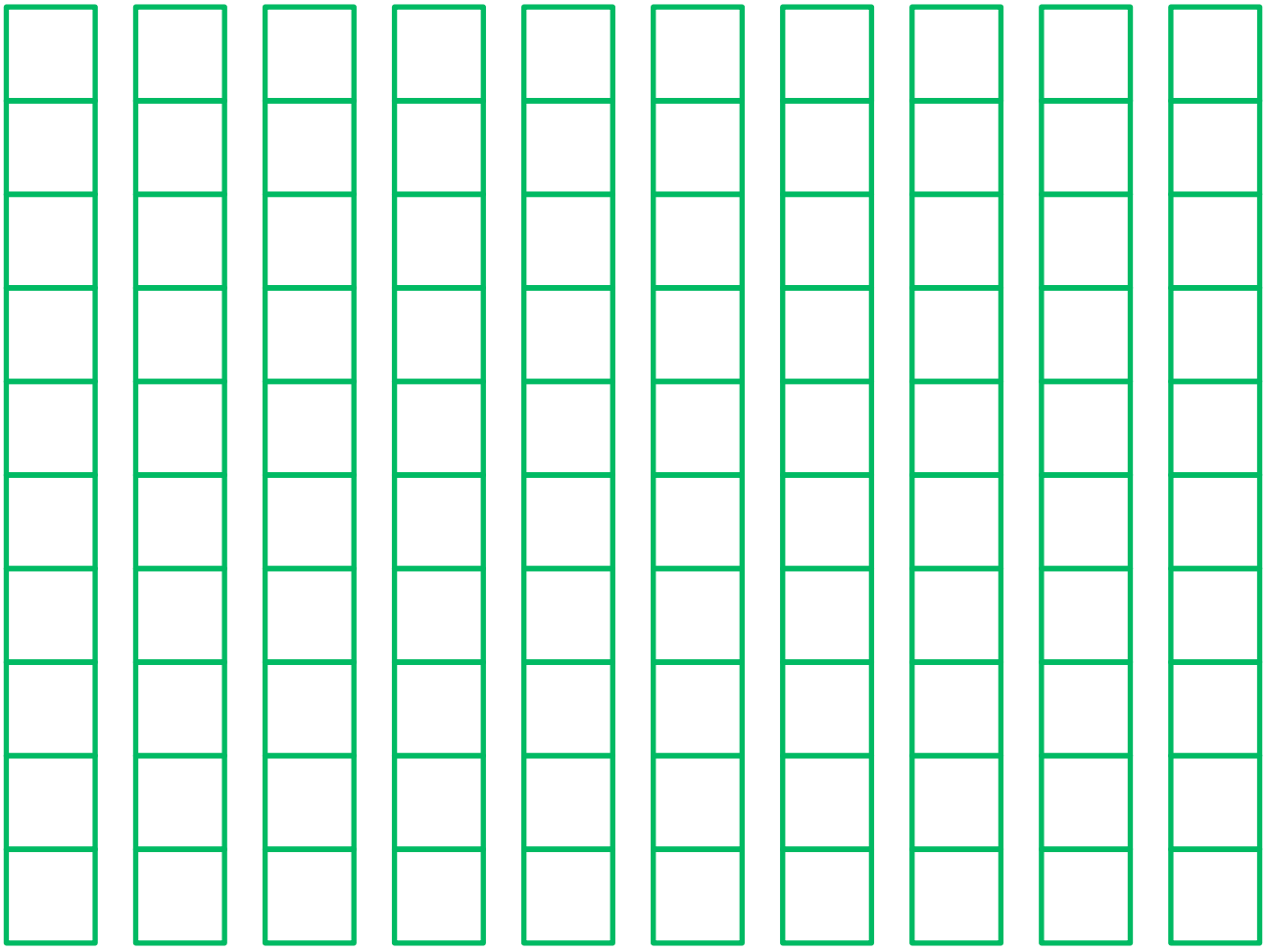

Build each block tower with the correct number of blocks.

2 4 7 5 1 9 3 6 8 10

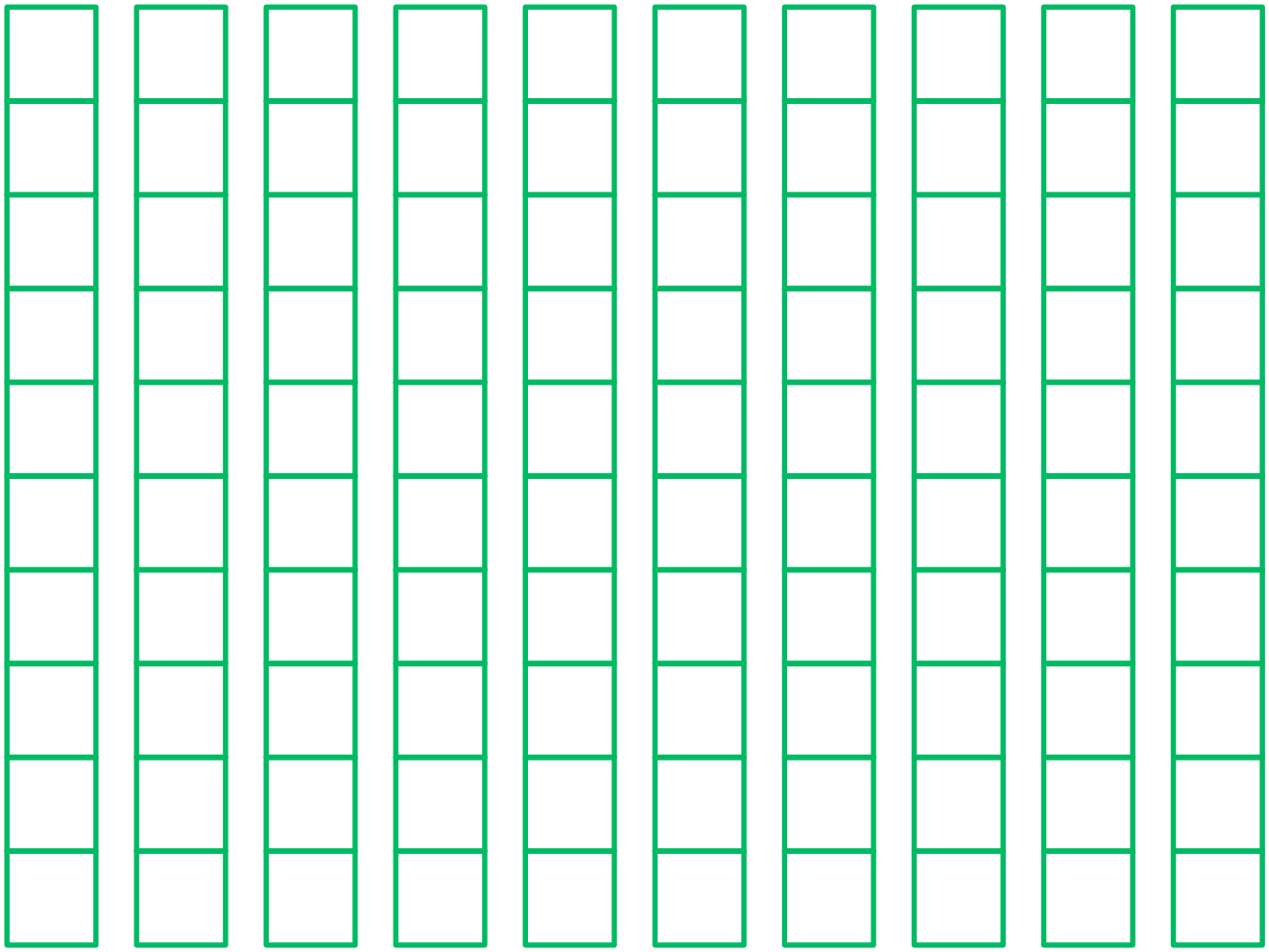

Build each block tower with the correct number of blocks.

10 4 8 5 7 6 1 3 9 2

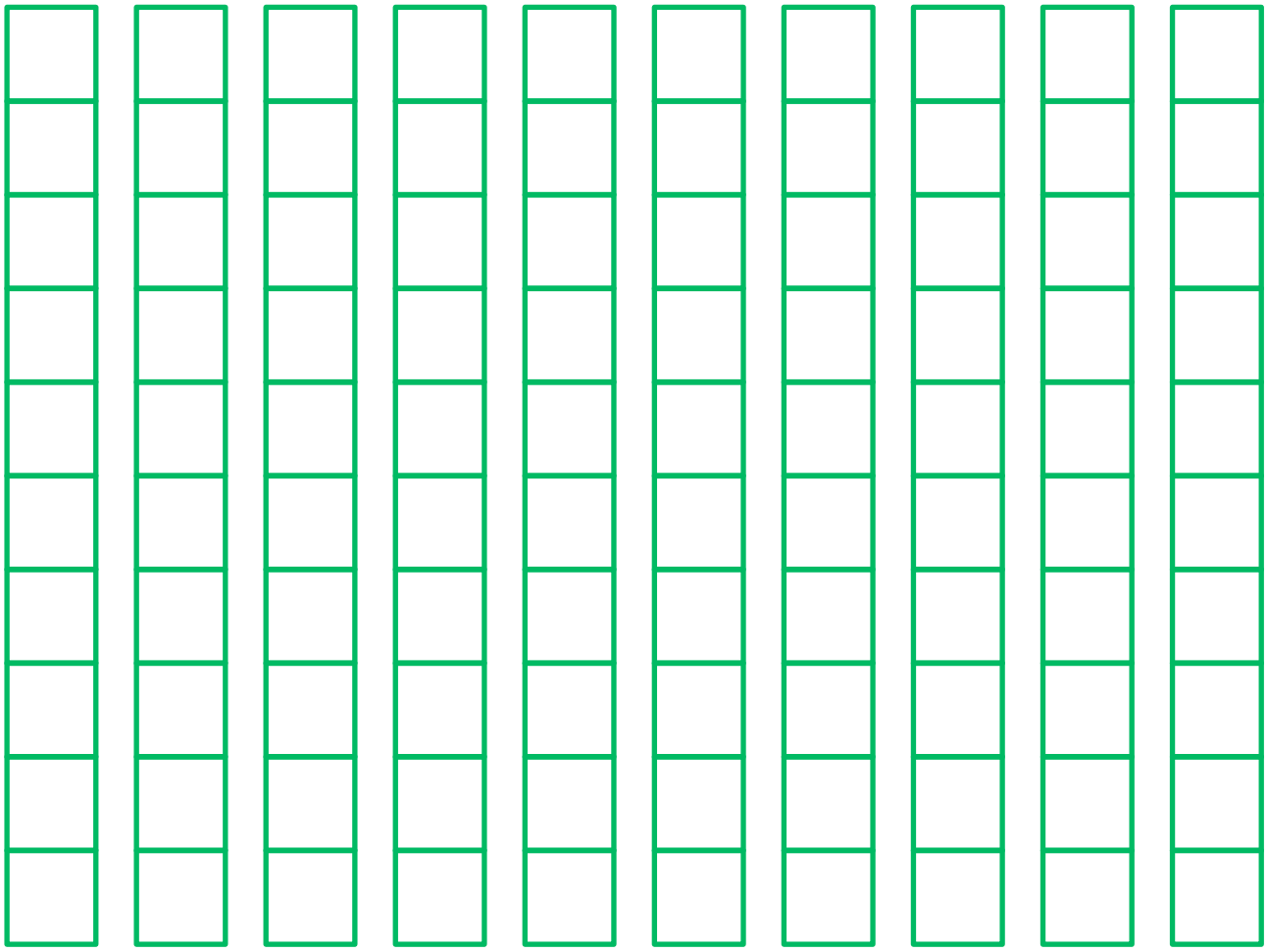

Build each block tower with the correct number of blocks.

3 5 9 1 10 7 2 8 6 4